Name:_____ Date:_____

Writing Equations

Directions: Write the equation of each graph:

a. Using $y = \sin x$ as the parent function and

b. Using $y = \cos x$ as the parent function.

1.

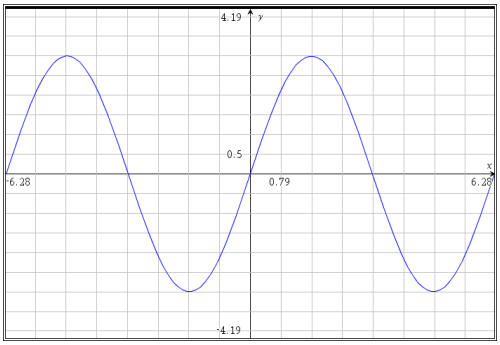

2.

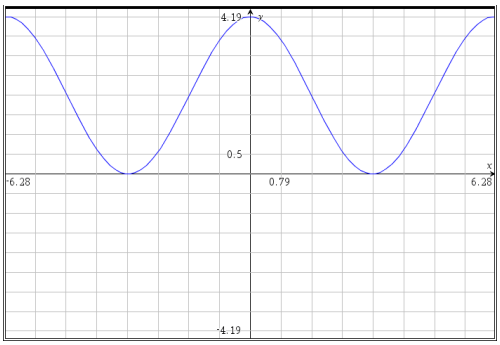

3.

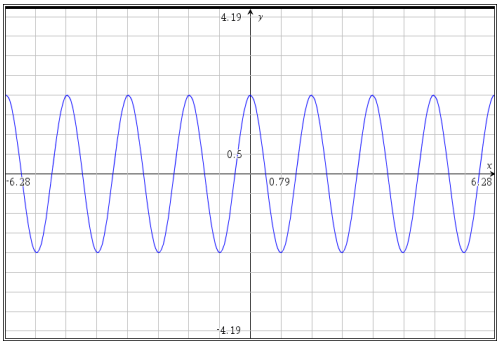

4.

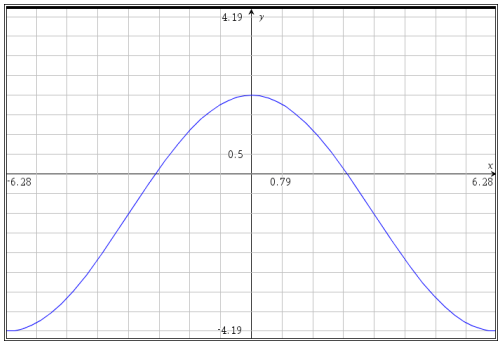

5.

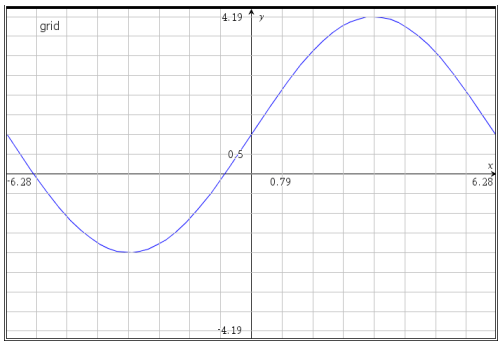

6.

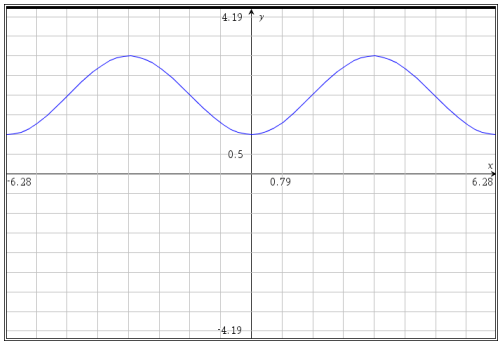