Name: _____ Period: _____

Checkpoint 6D *Integrated Math 2*

Answer the questions thoroughly including any necessary math or explanations.

Calculate the base area and volume of the figure. Circle both values.

1)

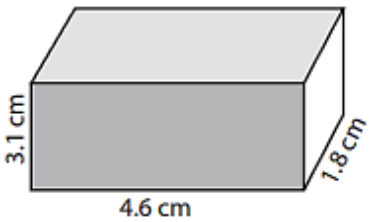

2)

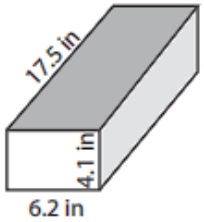

3)

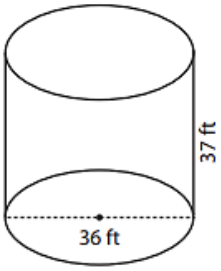

4)

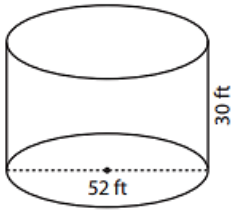

5)

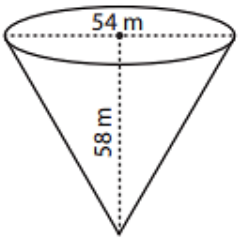

6)

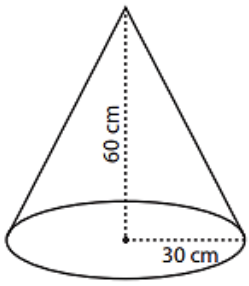

7)

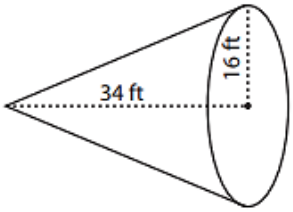

8)

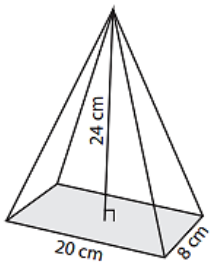

9)

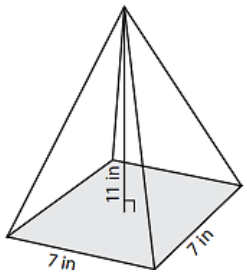

10)

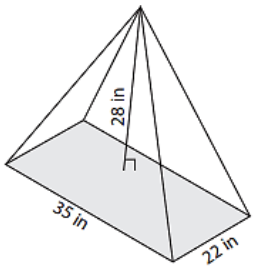

11)

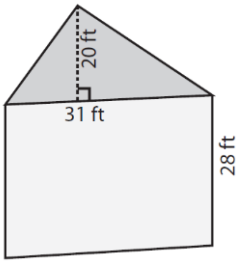

12)

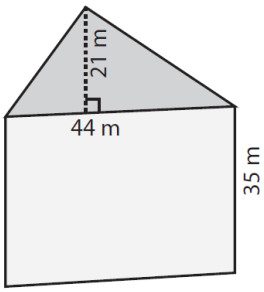

13)

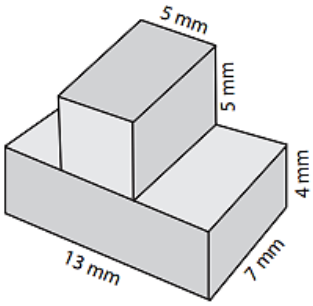

14)

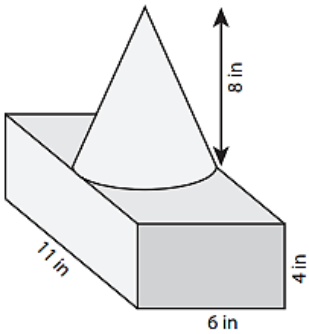

15)

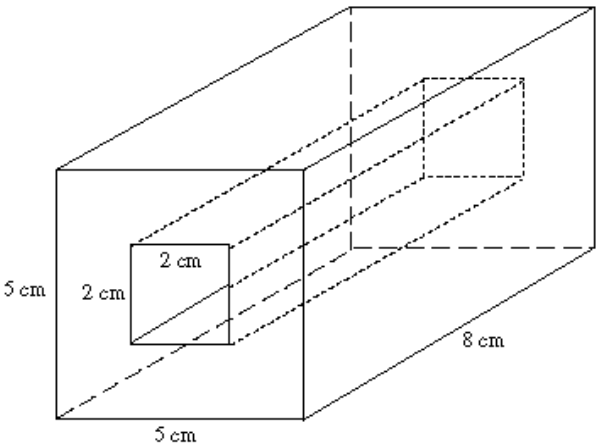

A rectangular prism is removed from another prism. How much volume of the prism is left? Round your answer to the nearest hundredth.