Name: _____ Name: _____

Rally Coach

Take turns completing each problem. (You can ask for help from your partner.)
Find the value of *x*. Round your answers to the nearest degree.

1. 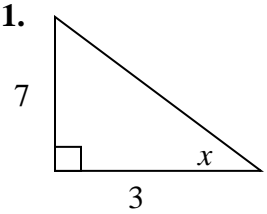	**1.** 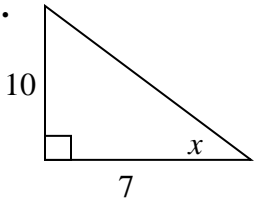
2. 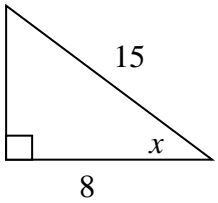	**2.** 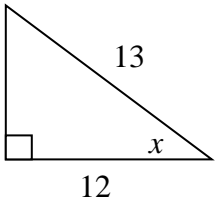
3. 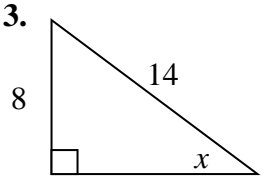	**3.** 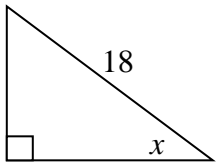
4. 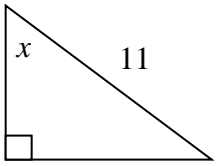	**4.** 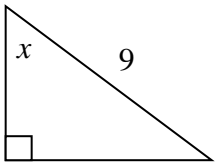
5. 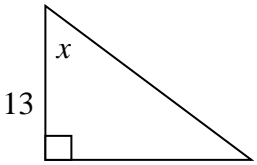	**5.** 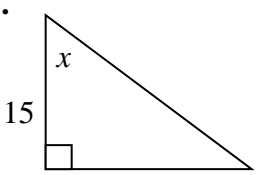